Name: _____ Period: _____ Date: _____

Thanksgiving Color Match Activity CONGRUENCE IN OVERLAPPING TRIANGLES

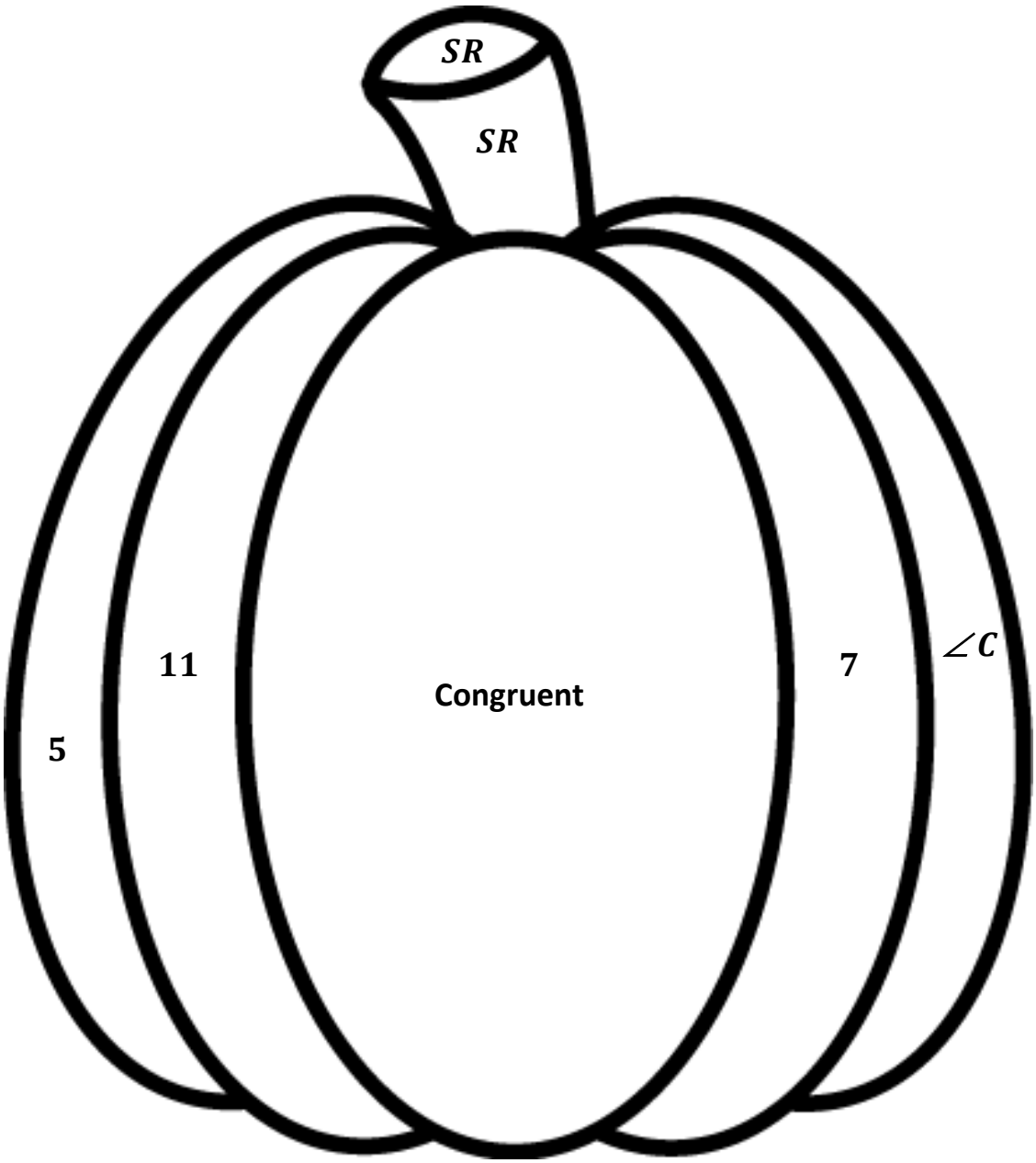

Copyright © GeometryCoach.com

GeometryCoach.com

Directions: Answer the questions. Find your answer on the Thanks-Giving Pumpkin. Then color according to your answers.

1.

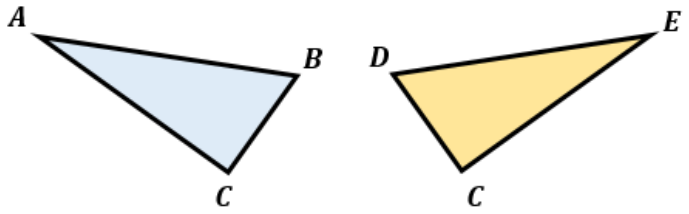

The common angle in the triangles below is angle _____. **(ORANGE)**

2.

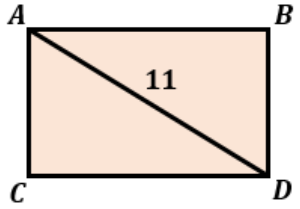

What is the length of the common side in the triangles below? **(RED)**

3.

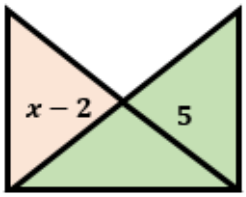

If the two triangles below are congruent, what is the value of x? **(ORANGE)**

4.

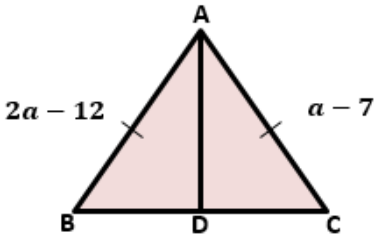

What is the value of a in the figure given below? **(RED)**

5. If ∠RTS ≅ ∠PTS and PT ≅ TR, then the two triangles below are _____. **(GREEN)**

6.

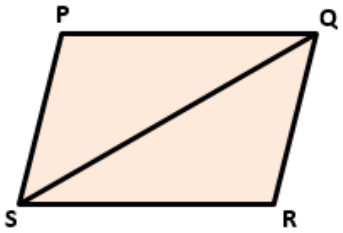

If the two triangles below are congruent, the length of segment PQ is same as _____. **(GREEN)**

Copyright © GeometryCoach.com

GeometryCoach.com

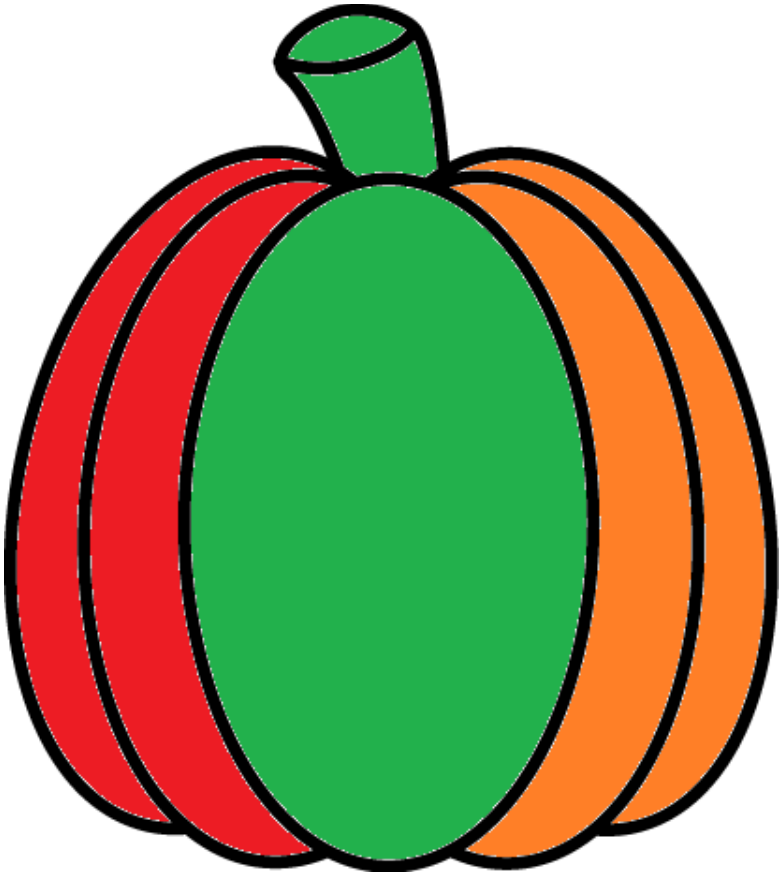

Answers:

1. $\angle C$
2. 11
3. 7
4. 5
5. Congruent
6. SR

Copyright © GeometryCoach.com

GeometryCoach.com